Cuaderno de trabajo

Aprendiendo las Sumas y Restas en la Recta Numérica

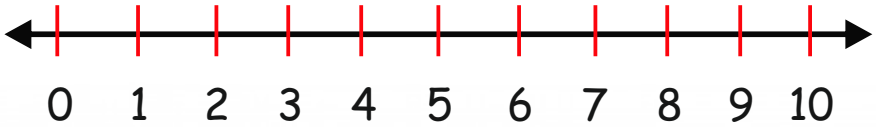

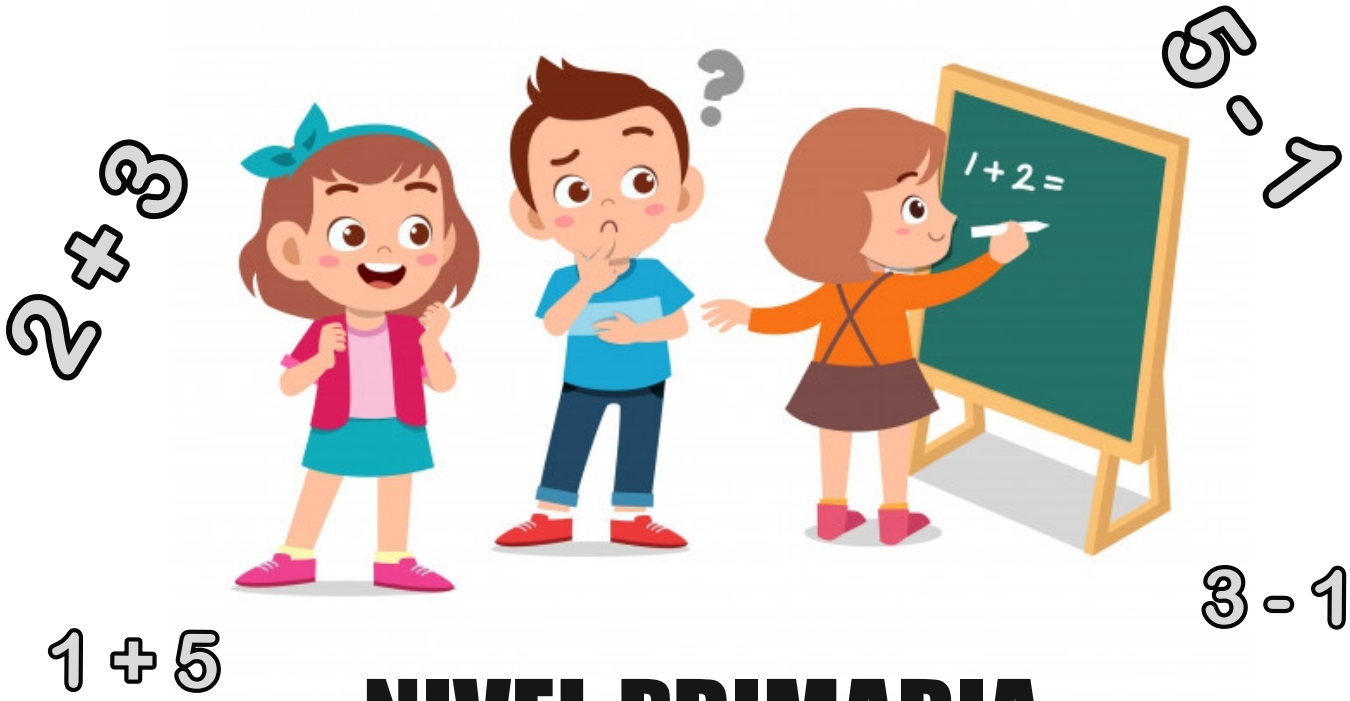

NIVEL PRIMARIA

Nombres:

DESCARGAR / MATERIAL / GRATIS

www.materialeducativodoc.com

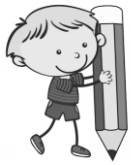

Suma en la recta numérica

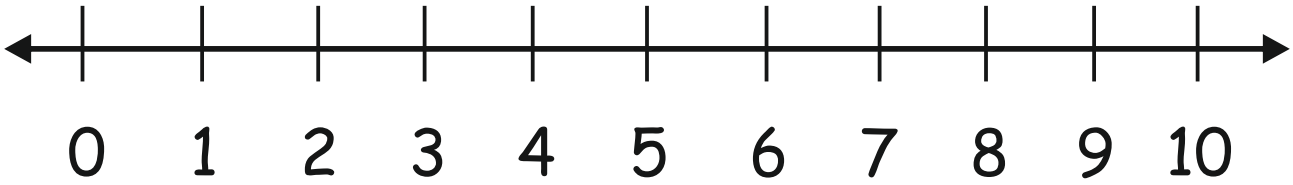

3 + 2 = ☐

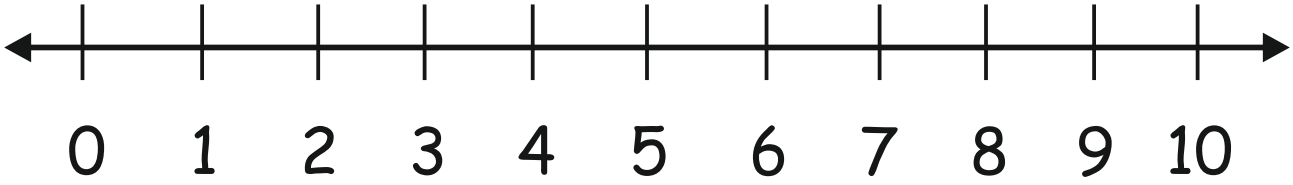

1 + 5 = ☐

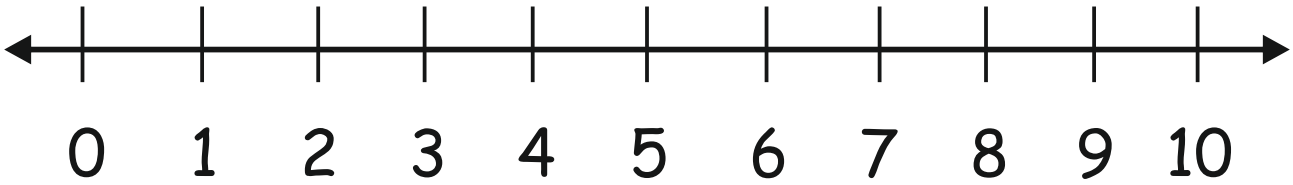

2 + 6 = ☐

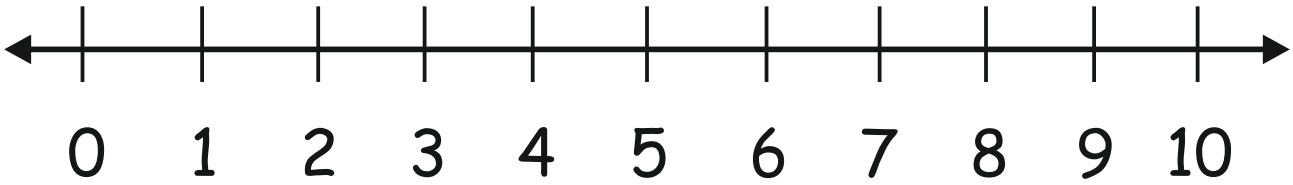

4 + 3 = ☐

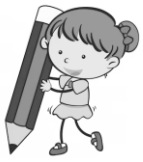

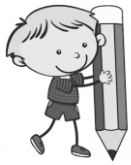

Suma en la recta numérica

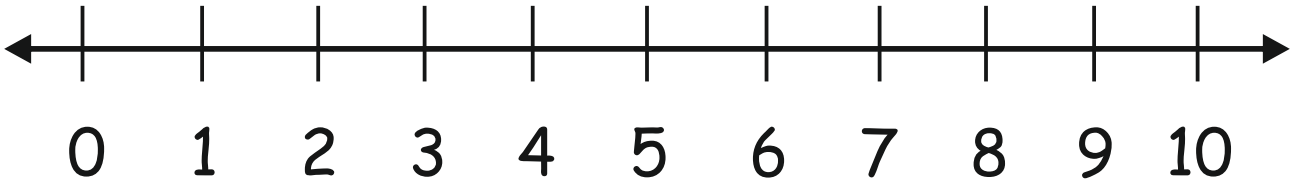

5 + 4 = ☐

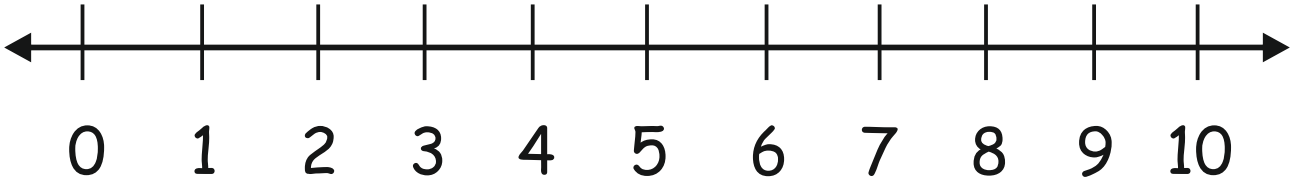

3 + 6 = ☐

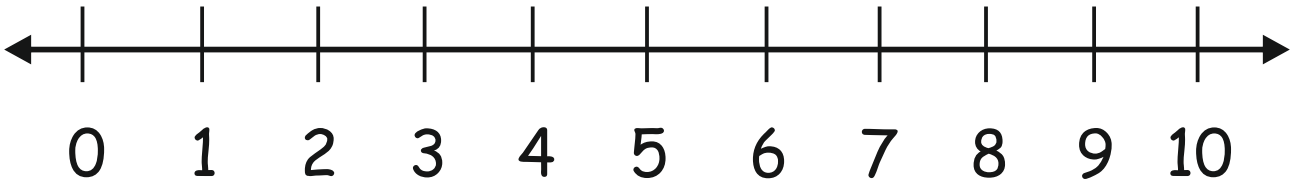

2 + 2 = ☐

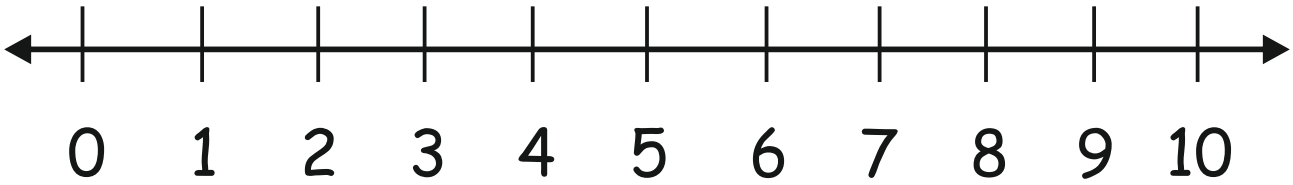

6 + 1 = ☐

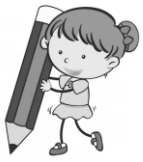

Material elaborado por: www.materialeducativodoc.com

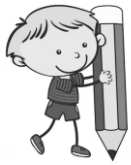

Suma en la recta numérica

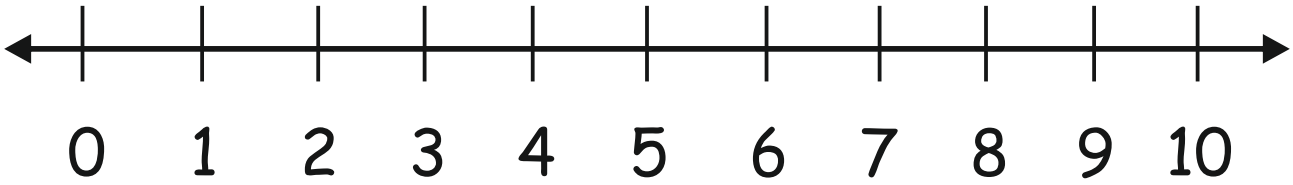

7 + 3 = ☐

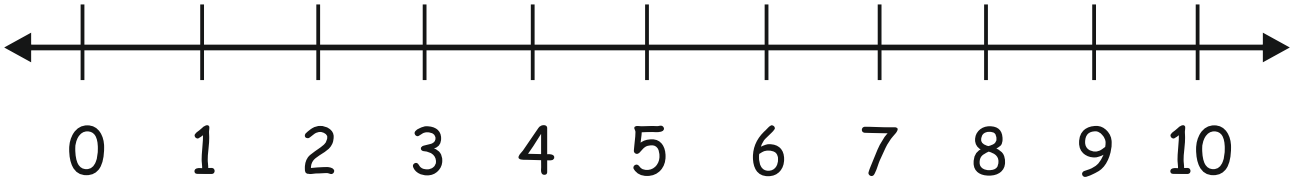

3 + 6 = ☐

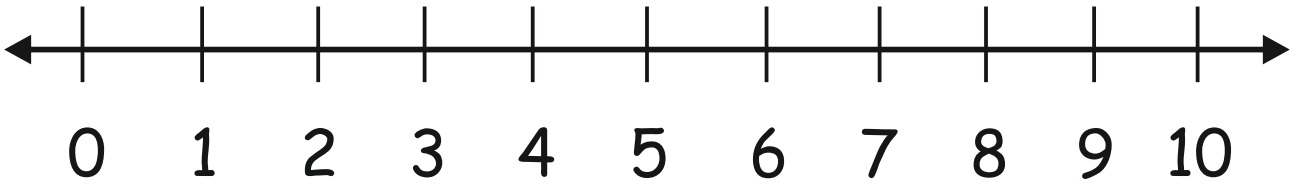

8 + 1 = ☐

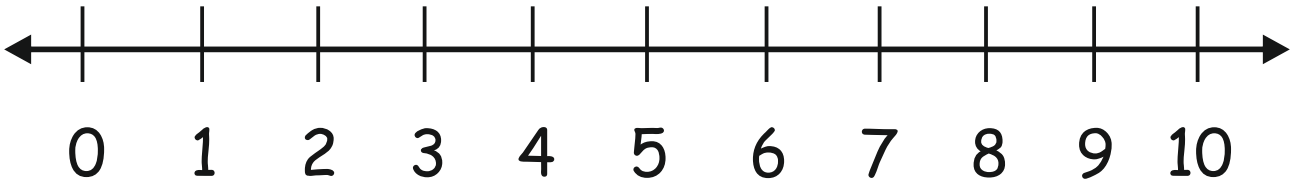

4 + 5 = ☐

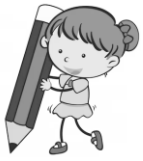

Material elaborado por: www.materialeducativodoc.com

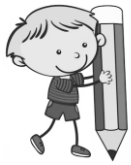

Resta en la recta numérica

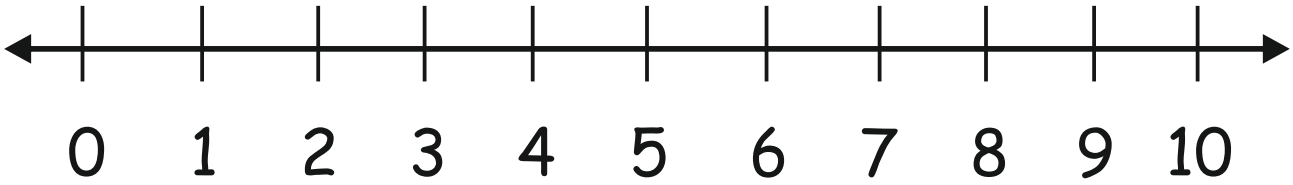

3 - 1 = ☐

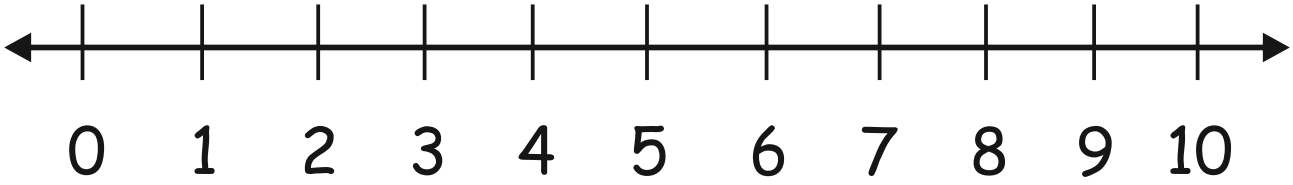

4 - 2 = ☐

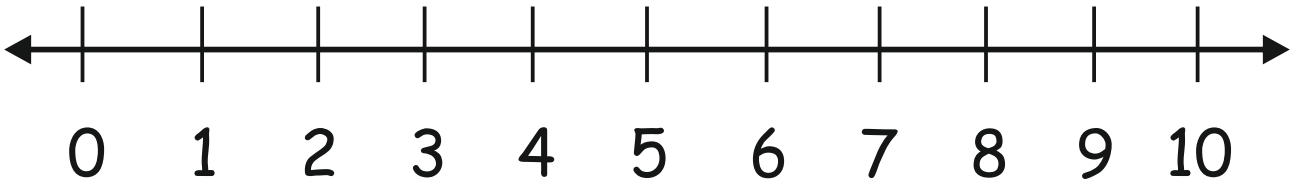

6 - 3 = ☐

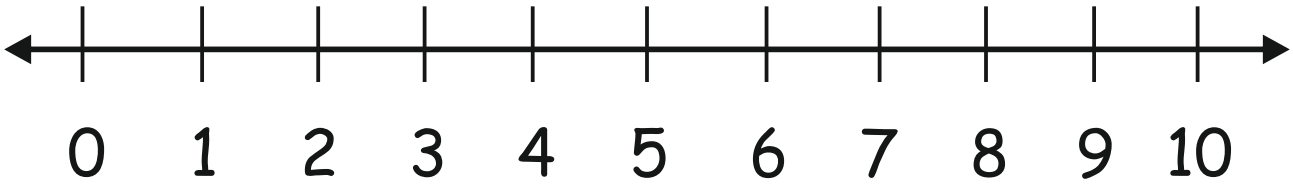

5 - 4 = ☐

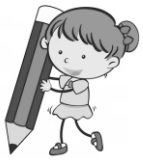

Material elaborado por: www.materialeducativodoc.com

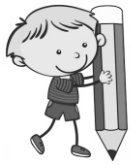

Resta en la recta numérica

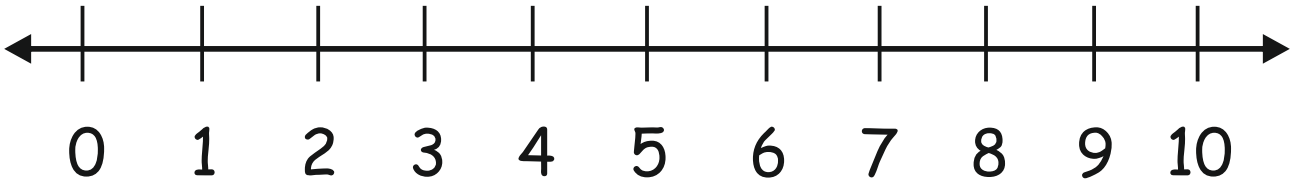

6 - 4 = ☐

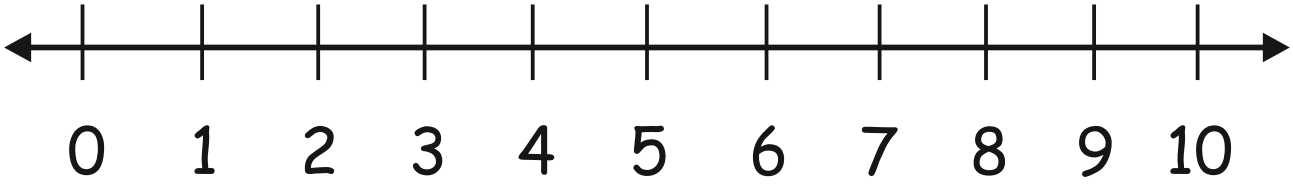

5 - 1 = ☐

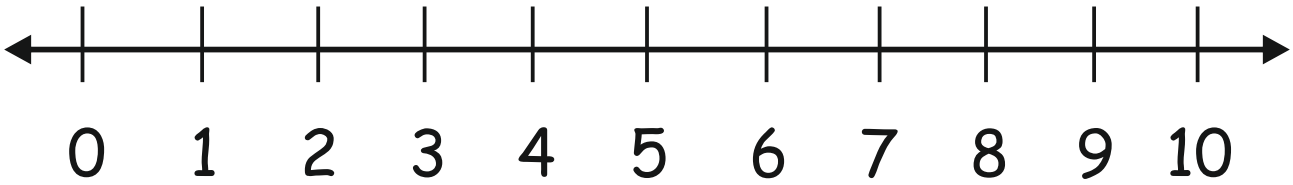

7 - 2 = ☐

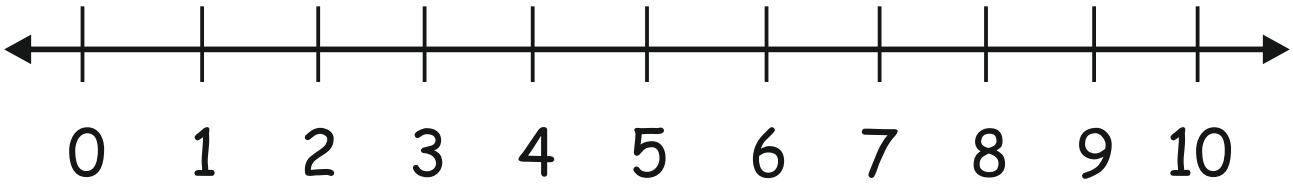

2 - 1 = ☐

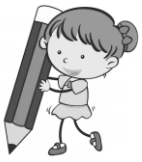

Material elaborado por: www.materialeducativodoc.com

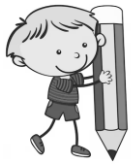

Resta en la recta numérica

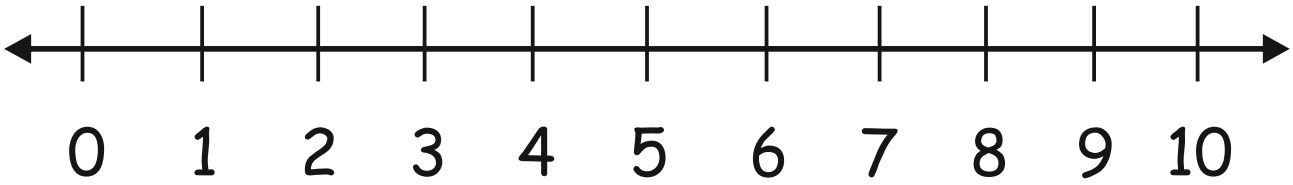

7 - 5 = ☐

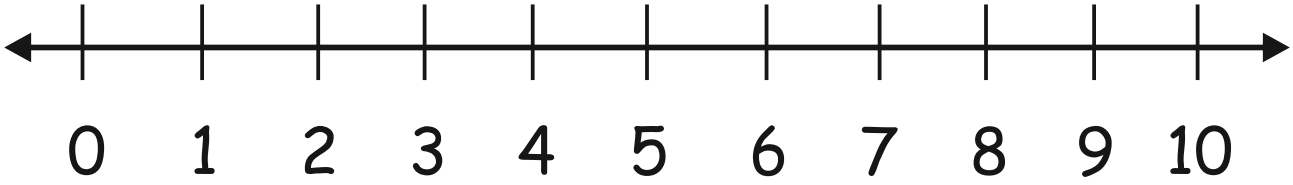

8 - 4 = ☐

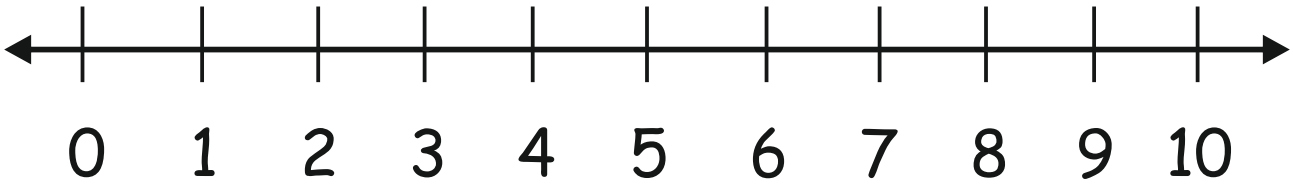

9 - 6 = ☐

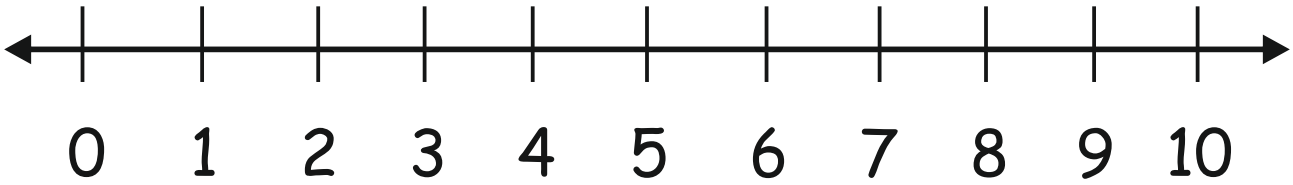

8 - 3 = ☐

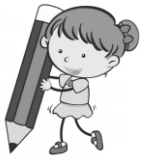

Material elaborado por: www.materialeducativodoc.com

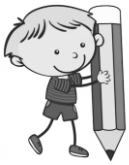

Suma y resta en la recta numérica

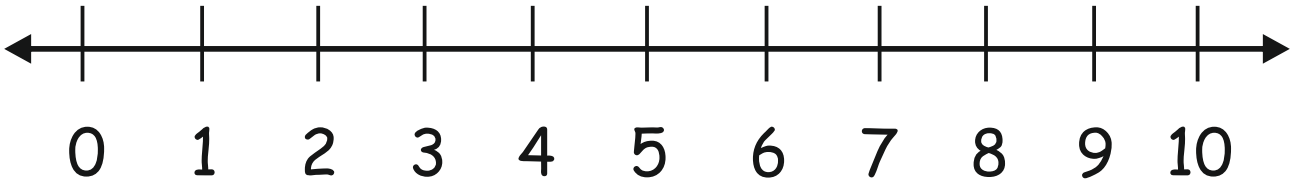

4 - 3 =	
2 + 5 =	
6 - 4 =	
7 + 1 =	
3 - 2 =	
8 + 2 =	
5 - 2 =	
1 + 5 =	

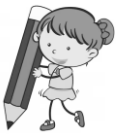

9 - 8 =	
3 + 4 =	
7 - 5 =	
6 + 3 =	
8 - 7 =	
4 + 1 =	
5 - 2 =	
2 + 6 =	

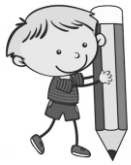

Completa el número que falta

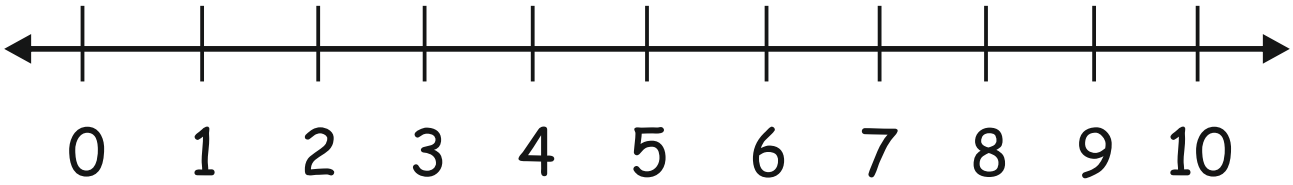

2 + _ = 5

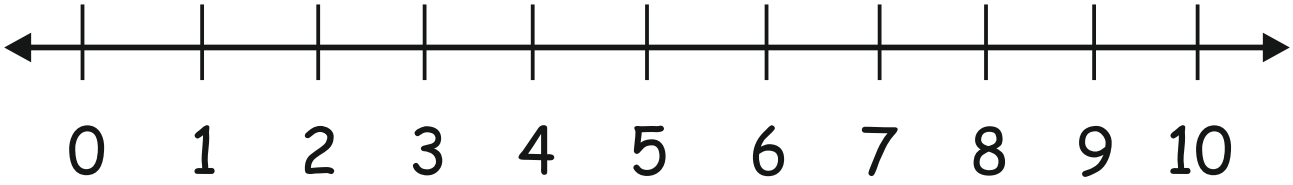

4 + _ = 7

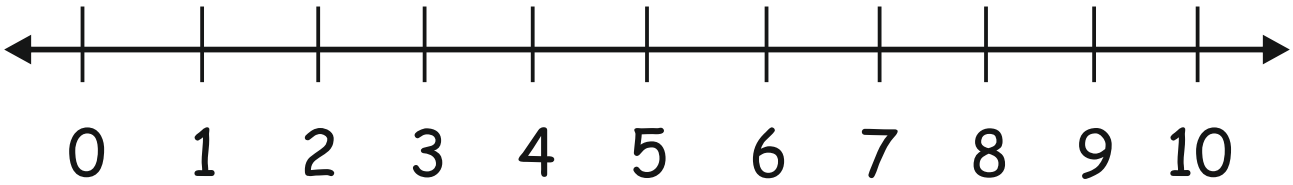

3 + _ = 4

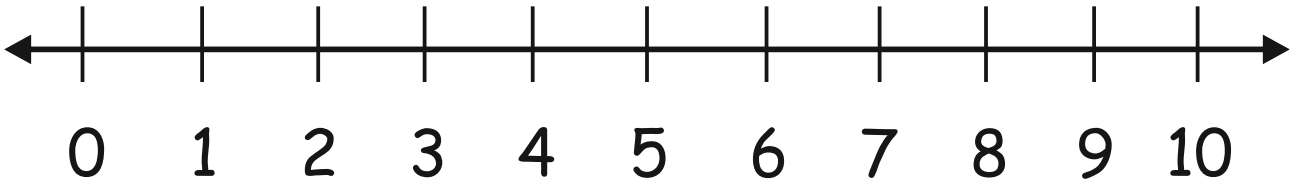

5 + _ = 8

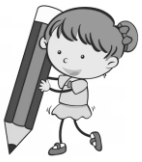

Material elaborado por: www.materialeducativodoc.com

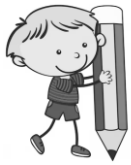

Completa el número que falta

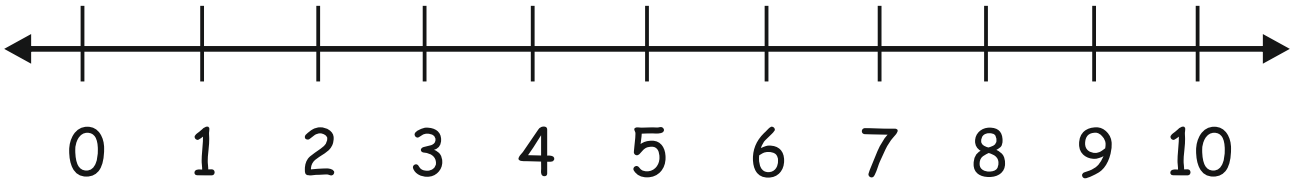

5 + _ = 9

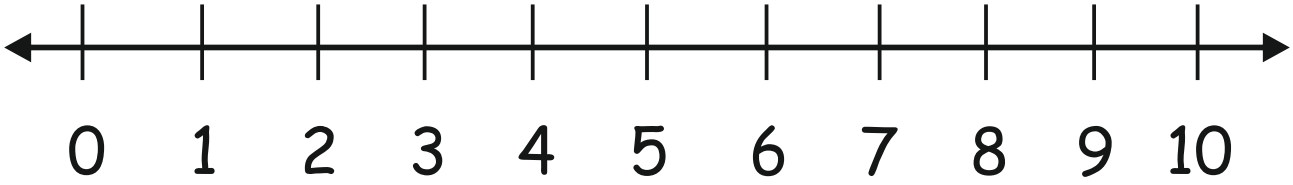

1 + _ = 5

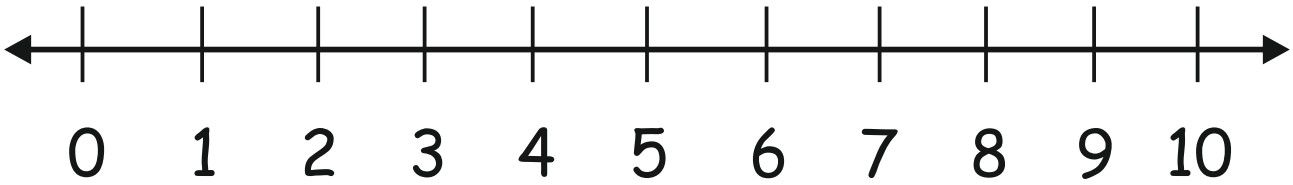

6 + _ = 8

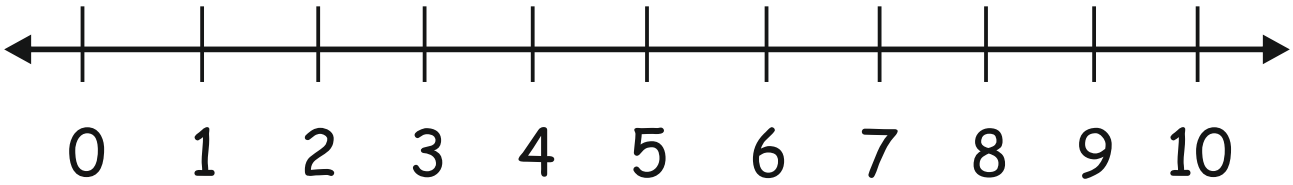

2 + _ = 3

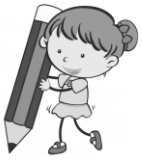

Material elaborado por: www.materialeducativodoc.com

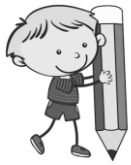

Completa el número que falta

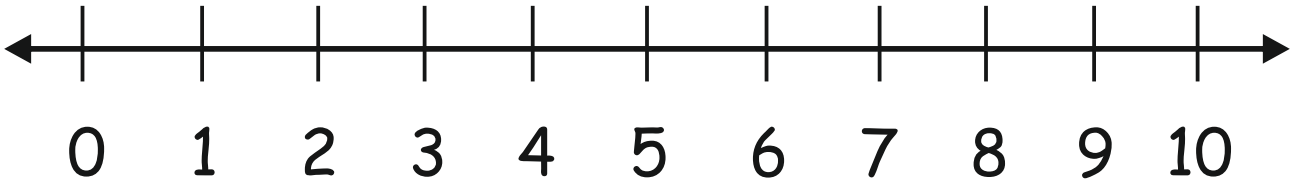

3 + _ = 4

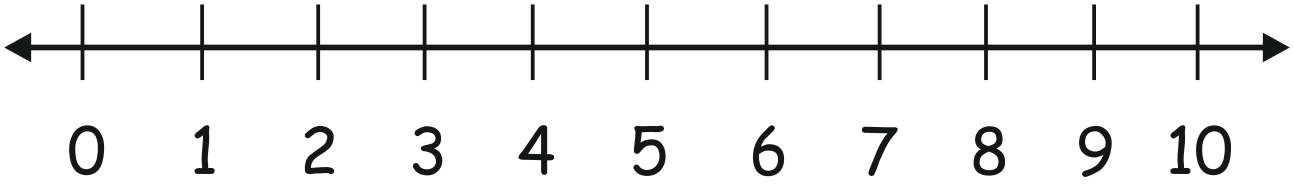

8 + _ = 9

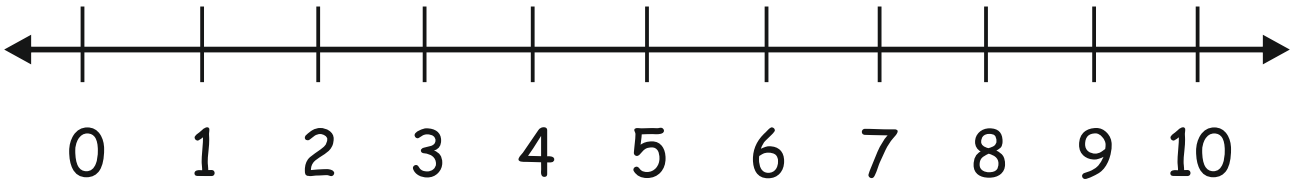

4 + _ = 7

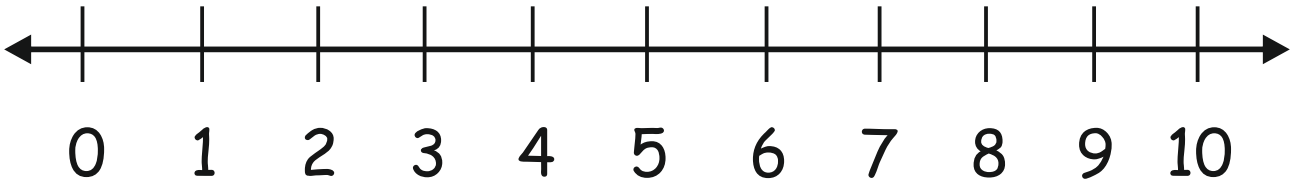

7 + _ = 8

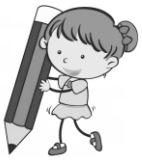

Material elaborado por: www.materialeducativodoc.com

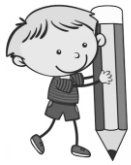

Completa el número que falta

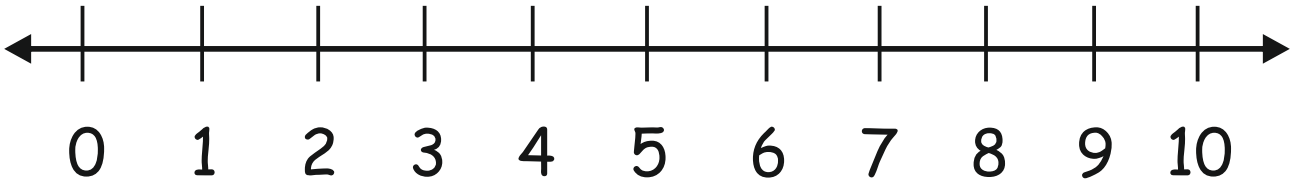

8 - _ = 4

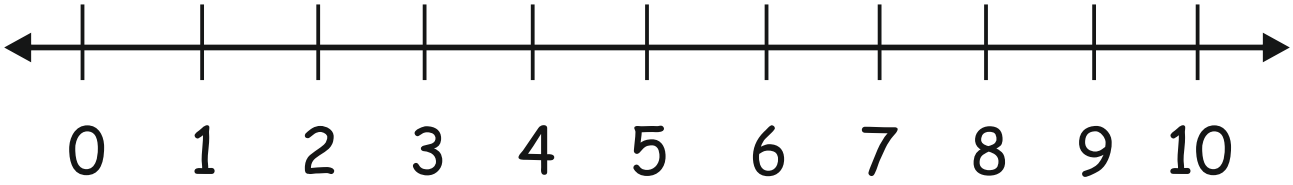

5 - _ = 2

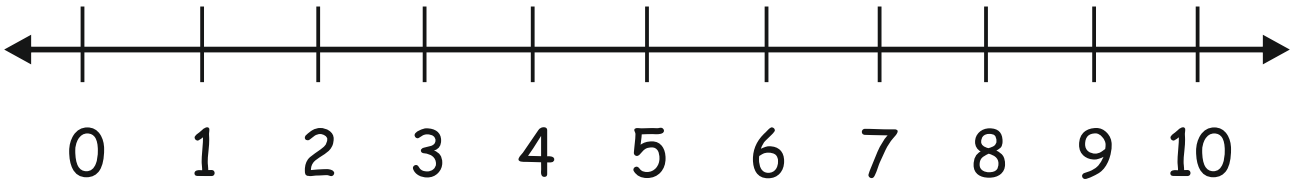

6 - _ = 3

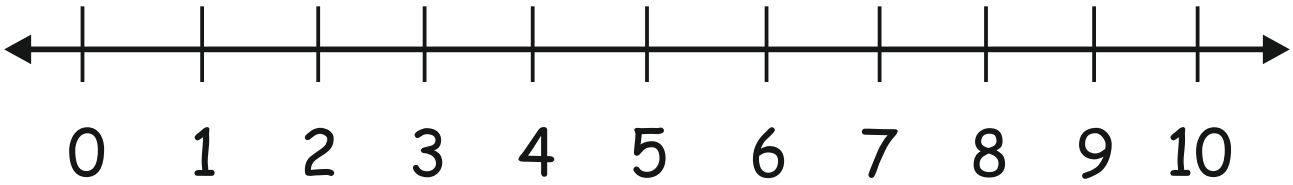

3 - _ = 1

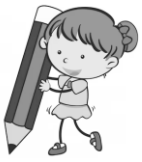

Material elaborado por: www.materialeducativodoc.com

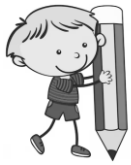

Completa el número que falta

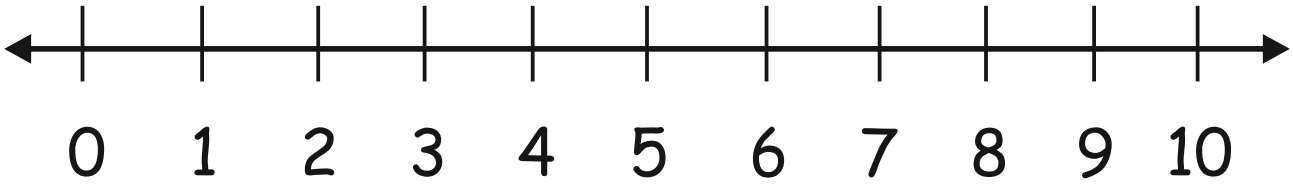

9 - _ = 3

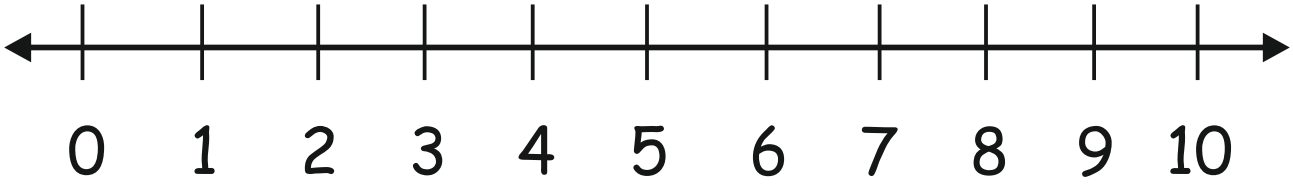

6 - _ = 1

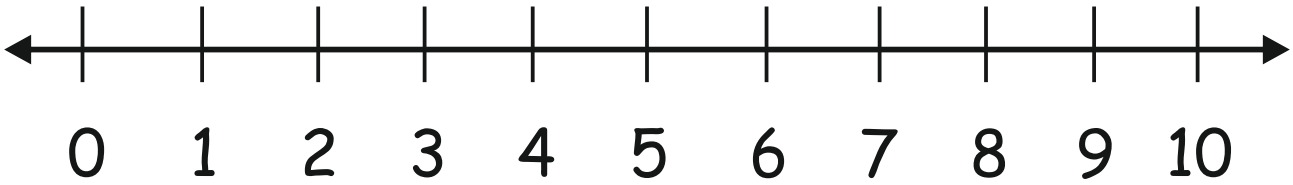

2 - _ = 1

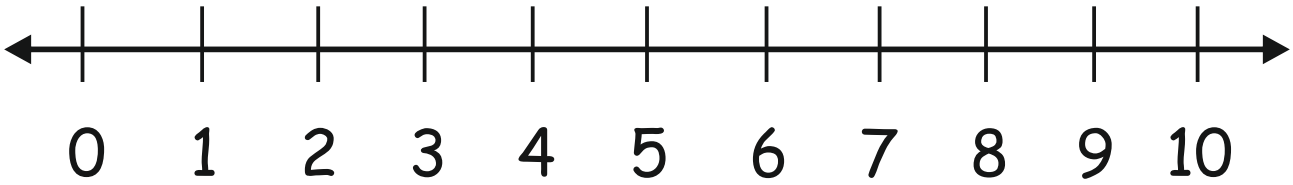

5 - _ = 4

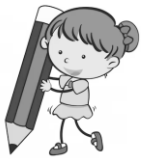

Material elaborado por: www.materialeducativodoc.com

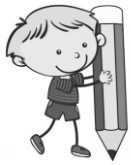

Completa el número que falta

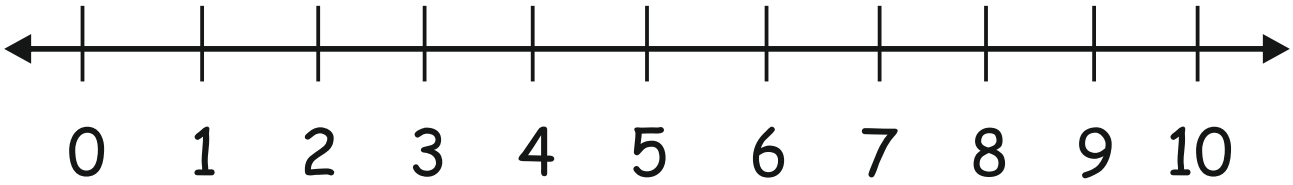

3 - _ = 2

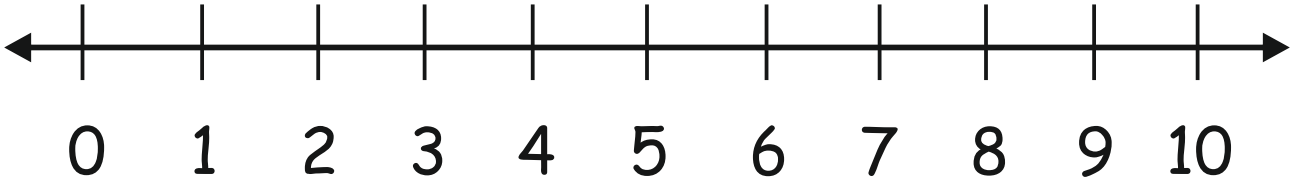

7 - _ = 5

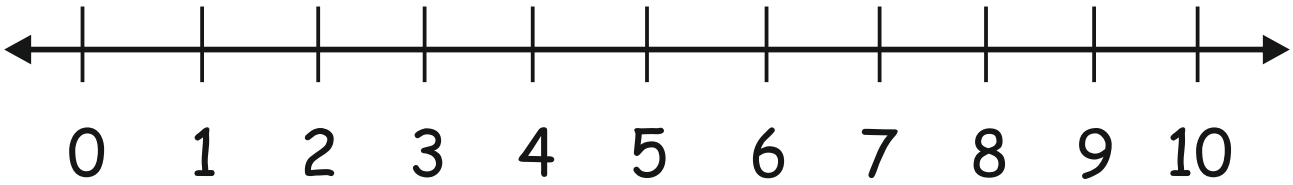

4 - _ = 3

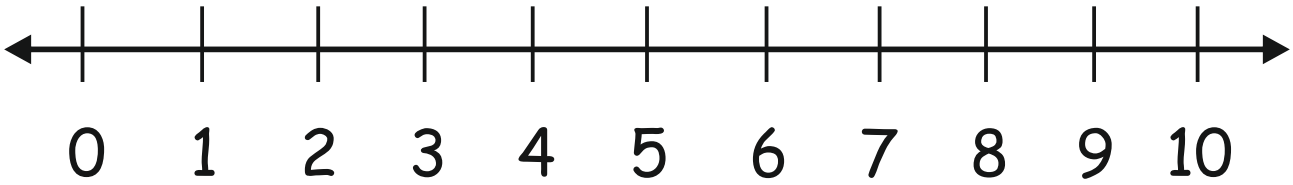

5 - _ = 1

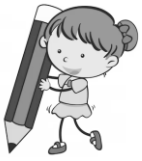

Material elaborado por: www.materialeducativodoc.com

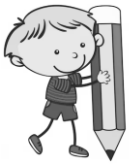

Suma en la recta numérica

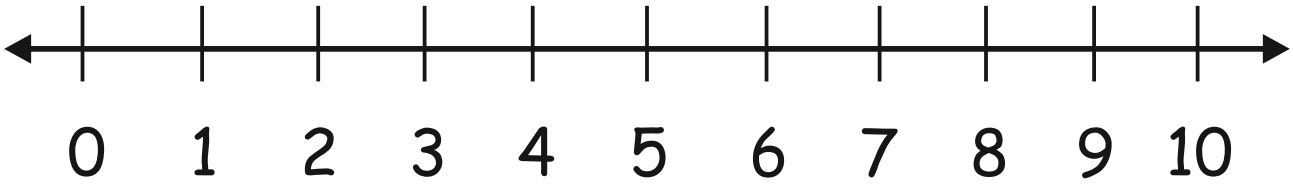

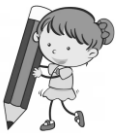

5 + 1 =	
3 + 4 =	
1 + 2 =	
4 + 5 =	
2 + 6 =	
6 + 3 =	
7 + 1 =	
8 + 2 =	

7 + 2 =	
5 + 4 =	
2 + 5 =	
4 + 1 =	
3 + 2 =	
6 + 3 =	
1 + 8 =	
9 + 1 =	

Recurso Didácticoelaborado por Material Educativo para Docente

Encuentra más materiales en los siguientes enlaces:

www.materialeducativodoc.com

www.materialeducativoparadocente.blogspot.com

Encuentranos en Facebook

https://www.facebook.com/materialeducativoparadocente

Material Educativo
para Docente